OCEAN ANIMAL COUNTING

How many are there?

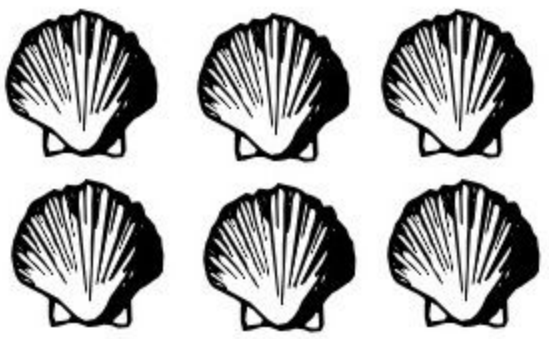

5 6 7

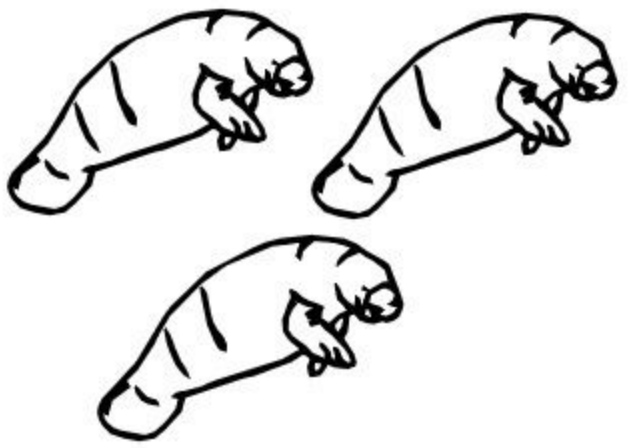

1 2 3

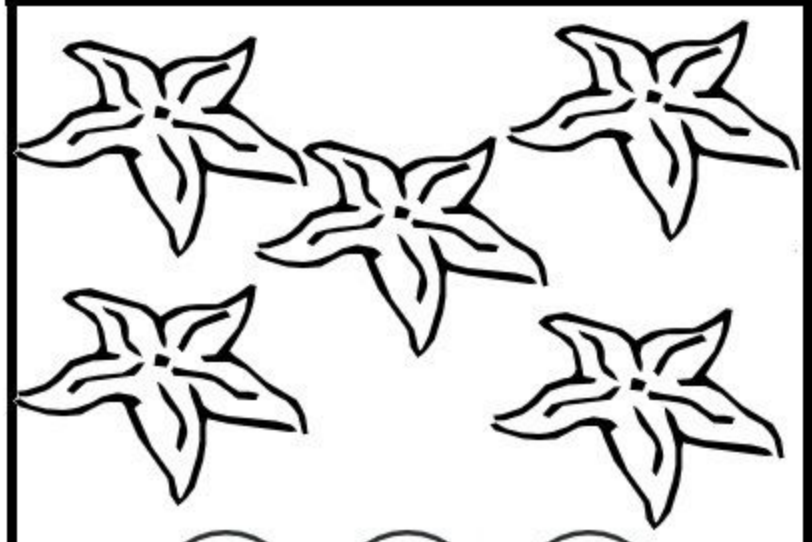

3 4 5

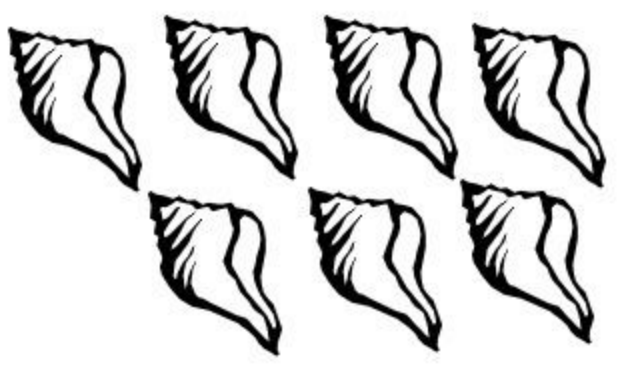

4 5 7

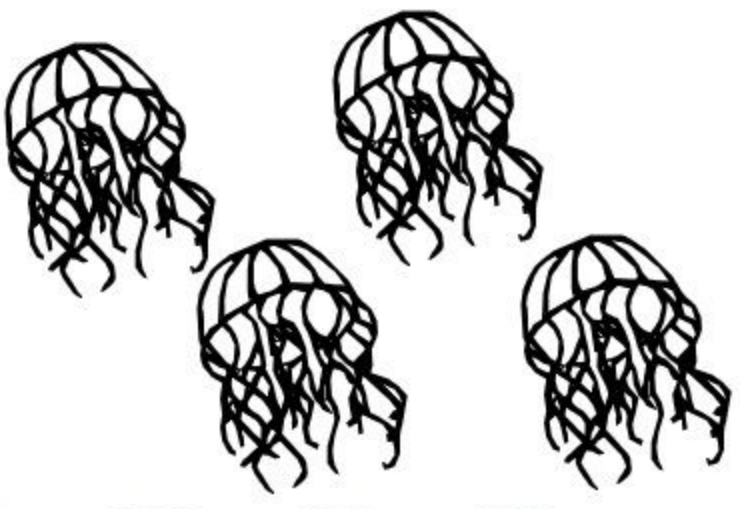

3 4 5

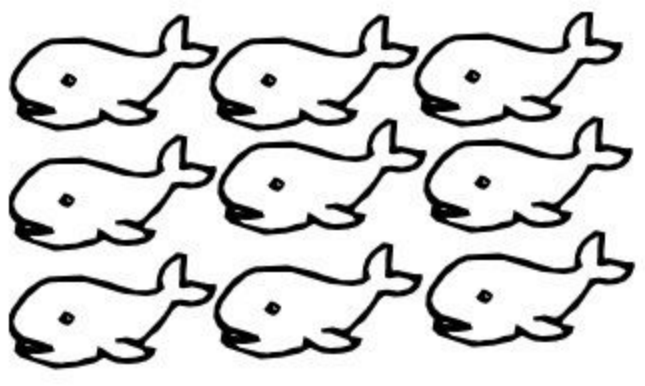

8 9 10

Copyright © 2017 Preschoolplanet.us All Right Reserved
More Worksheets at:
https://preschoolplanet.us/category/worksheets/